Total Synthesis of Divergolide I Submitted by Melinda

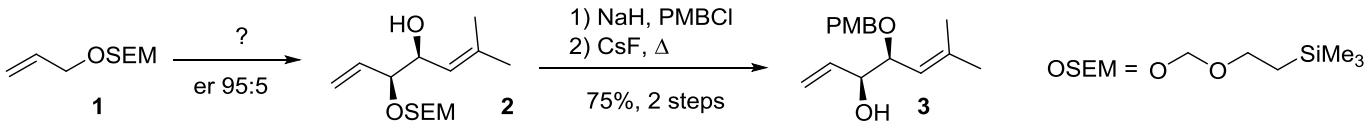

1)

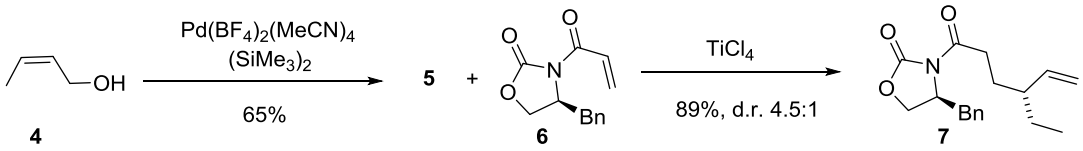

Propose a conditions/reagents to form compound **2** from **1**

2)

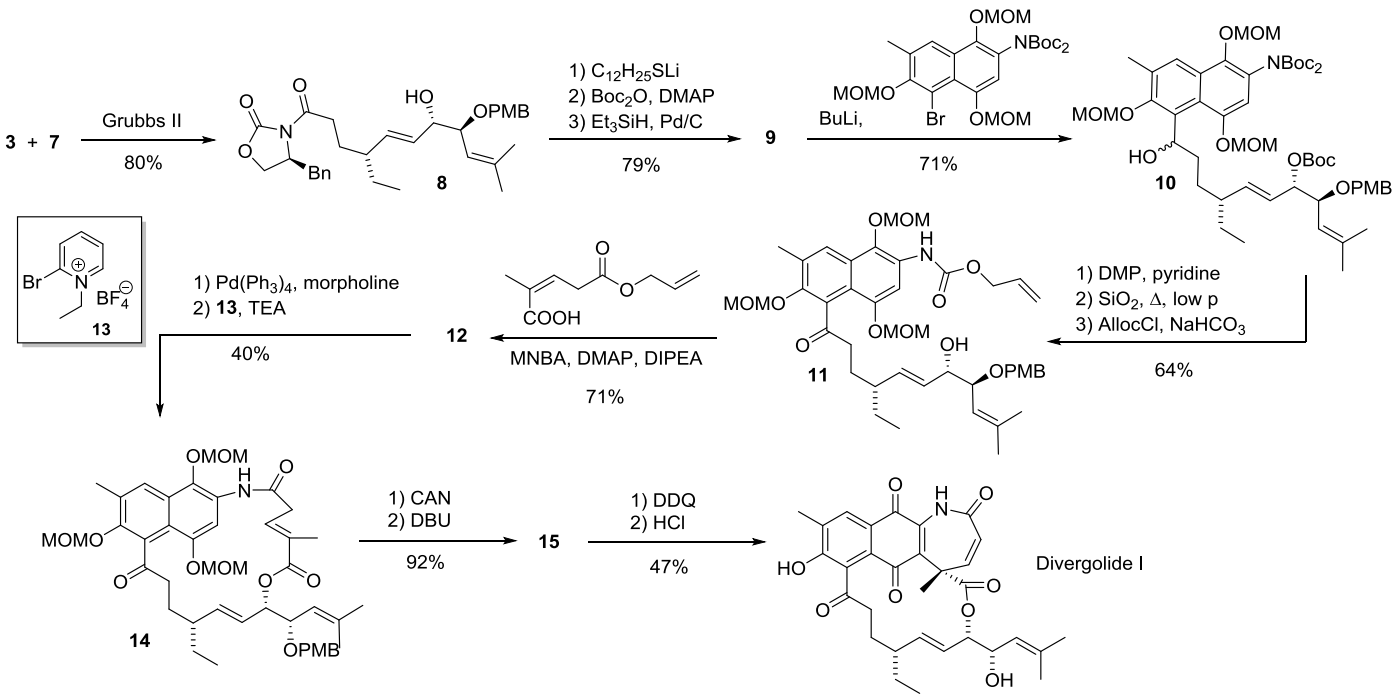

Give missing structure **5** and the mechanism of its formation

3) Give missing structure **9**

4) What is compund **12**? How is macrolide **14** formed?

5) Give missing structure **15** and the mechanism. Can you imagine formation of other product(s) from compund **14** under these conditions?